1º ANO

MATEMÁTICA

RUBRICA :

Nome : _____

Data : ___/___/____

INFORMAÇÃO : _____

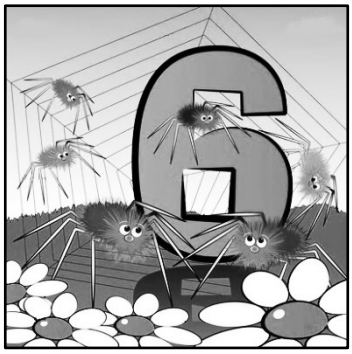

6	6						
6	6						
6	6						

Observa e descreve a imagem.

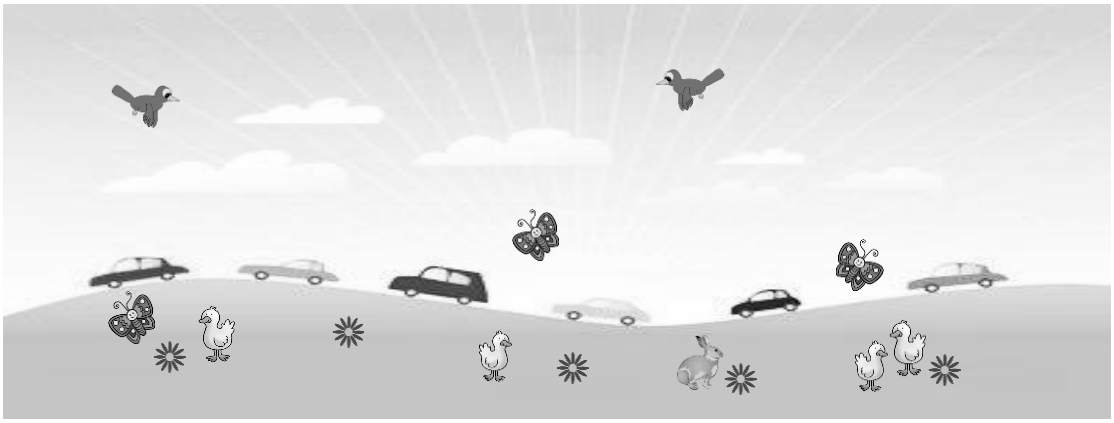

Quantos elementos de cada existem?

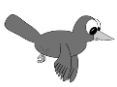

• •

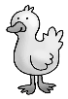

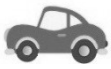

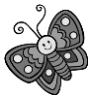

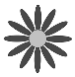

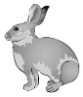

Faz conjuntos com 6 (seis) macacos.

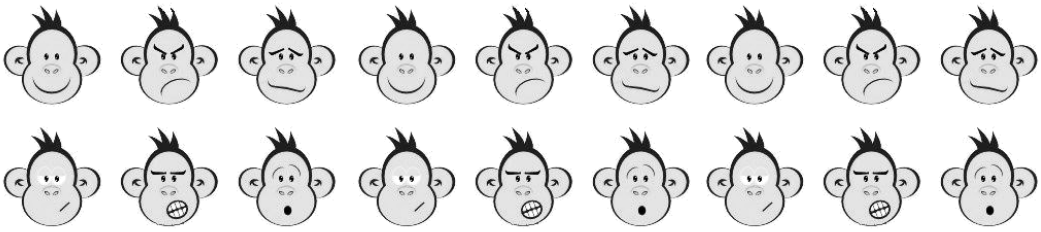

Pinta os elementos do conjunto que tem 6 (seis) flores.

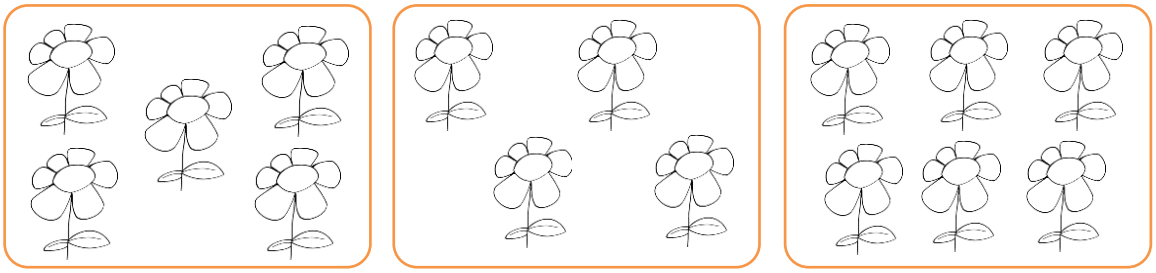

2 Completa, de acordo com os valores das setas.

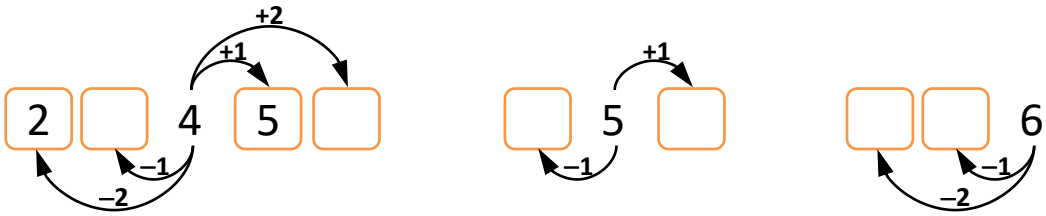

Desenha, de modo a que cada conjunto tenha 6 (seis) peixes.

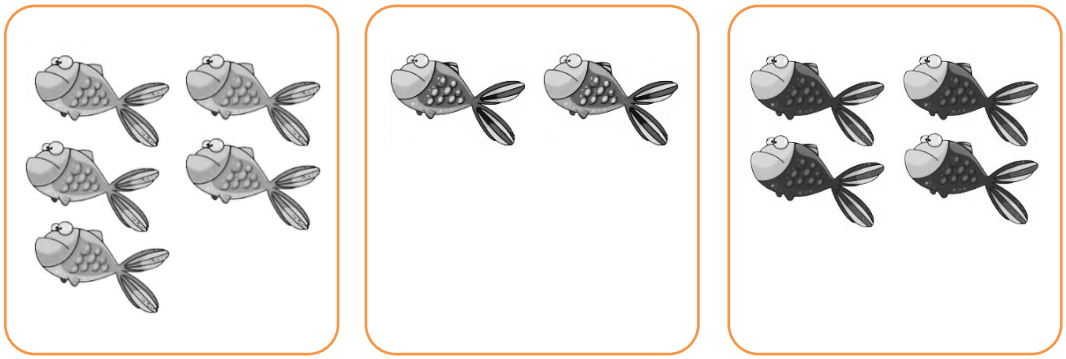

Desenha 6 (seis) estrelas.

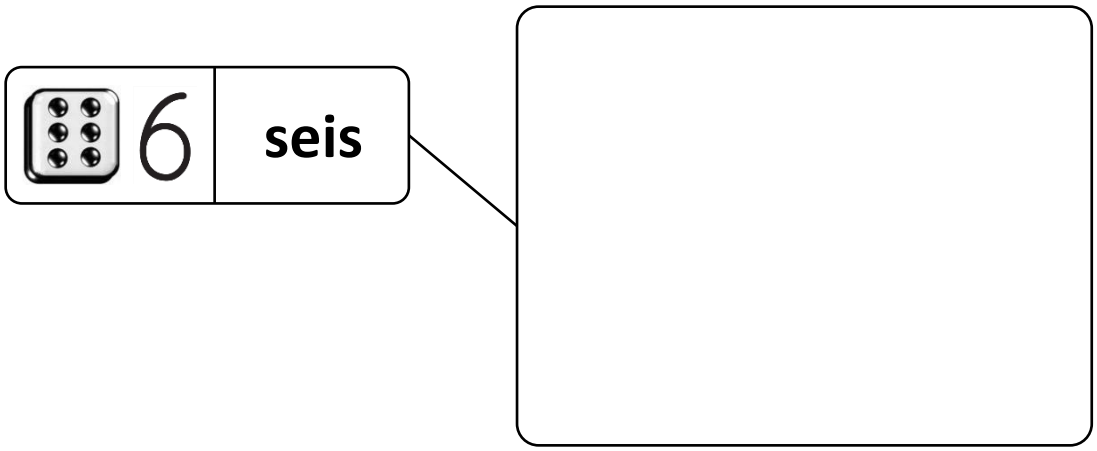